TELLING TIME

12-B SKILL : Tells time by half an hour

MATHEMATICS

undp - Assisted Project
UNITED NATIONS DEVELOPMENT PROGRAMME

BUREAU OF ELEMENTARY EDUCATION
Department of Education, Culture and Sports
Pasig City, Metro Manila
1997

INTRODUCTION

This Multi-Level Materials (**MLMs**) for Mathematics developed by the Bureau of Elementary Education through the assistance of the United Nations Development Programme (**UNDP**) under Project PHI/93/011 titled Support Programme for the Universalization of Quality Primary Education (**UQPE**) Through Strengthening of Multigrade Program in Philipine Education. These materials have been purposely prepared to supplement and complement learnings made through the basic texts. Each module constitutes the total learning process and may therefore be used not only to reinforce or enrich learning but also to develop a new lesson.

These multi-level materials are recommended for use in elementary schools in the country.

The Mathematics Writing Committee:

Buenaventurada A. Lozada - Chairman
Virginia T. Fernandez
Federico L. Reyno
Zosima C. Ventura
Cresenciana T. Bunagan
Rosalinda T. Serrano

Consultants :

Dr. Isabel V. Castro
Dr. Marcelina M. Miguel

Project Coordinators :

Ms. Corazon L. Galang
Ms. Merlita A. Nolido

Dr. Teresita G. Inciong
Director III
Bureau of Elementary Education

Dr. Lidinila M. Luis-Santos
Director IV
Bureau of Elementary Education

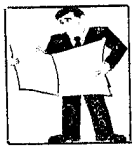

Let's Review

A. Tell the time.

7 o'clock

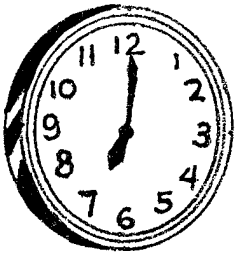

Give the time.

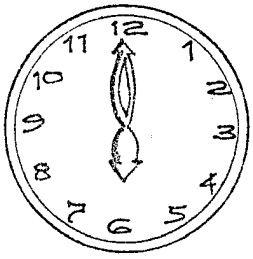

_____ o'clock

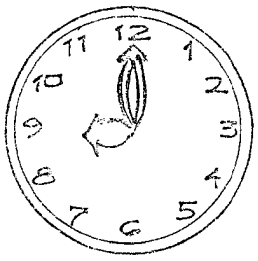

_____ o'clock

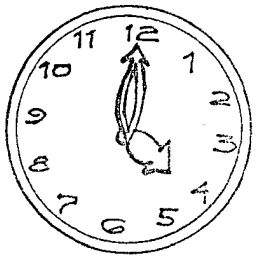

_____ o'clock

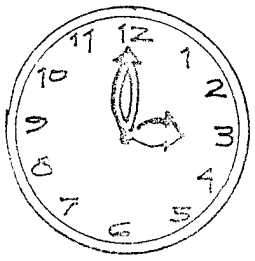

_____ o'clock

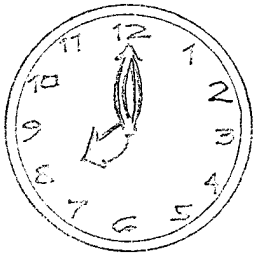

_____ o'clock

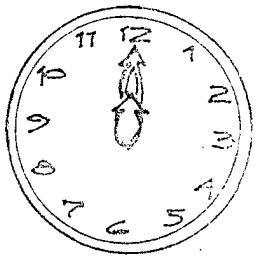

_____ o'clock

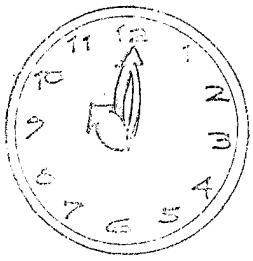

_____ o'clock

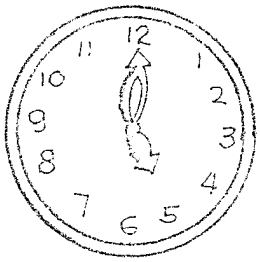

_____ o'clock

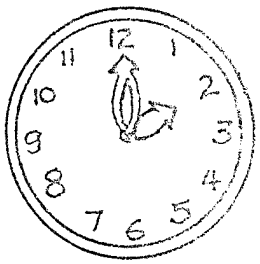

_____ o'clock

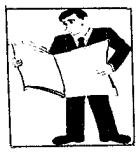

Let's Study

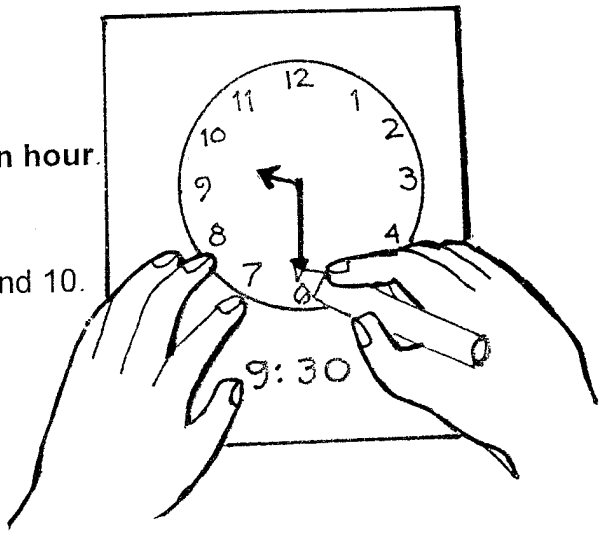

Learn how to tell time to the **half an hour**.
Look at this clock.
Look at the short hand.
It points halfway between hour 9 and 10.
Look at the long hand.
It points to 6.
The time is half an hour past 9.
It is 9:30.
It is read as nine thirty.

Let's try again:

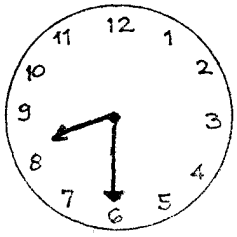

8:30

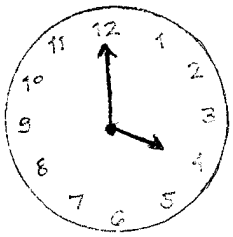

Give the time .

4:00

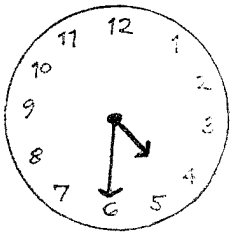

half an hour later

4:30

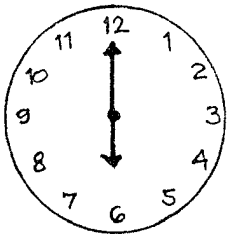

half an hour later

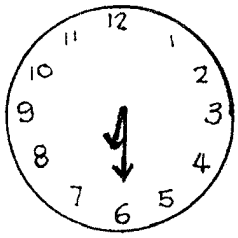

_____ _____

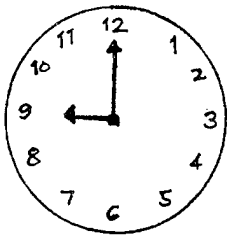

half an hour later

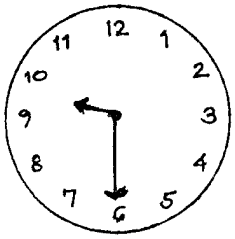

_____ _____

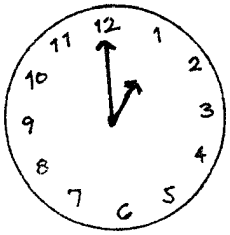

half an hour later

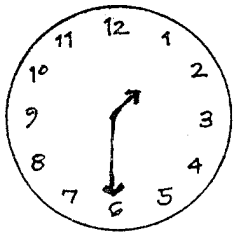

_____ _____

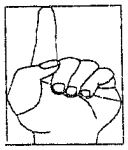

Remember :

Half an hour is equal to 30 minutes.

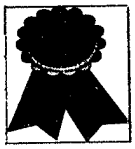

It is when the long hand points to 6.

Let's Practice

A. What time is it?

Example:

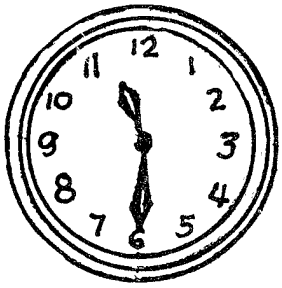

11:30

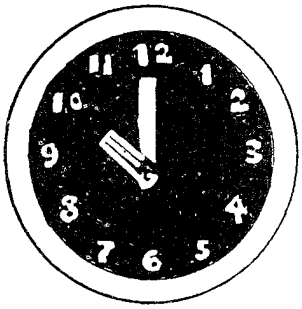

Give the time .

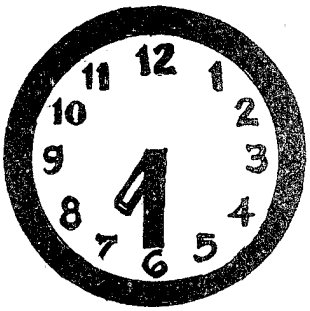

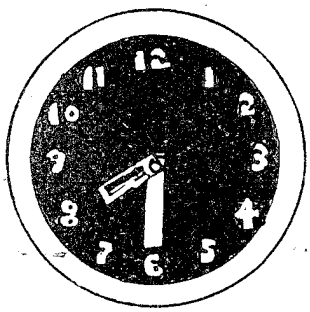

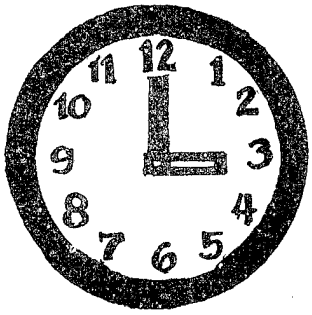

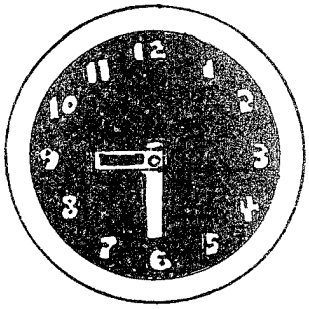

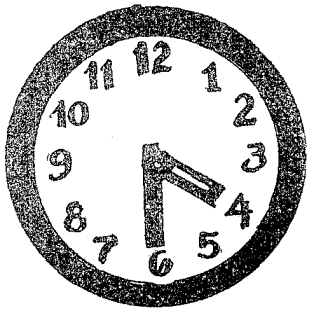

Test Youself

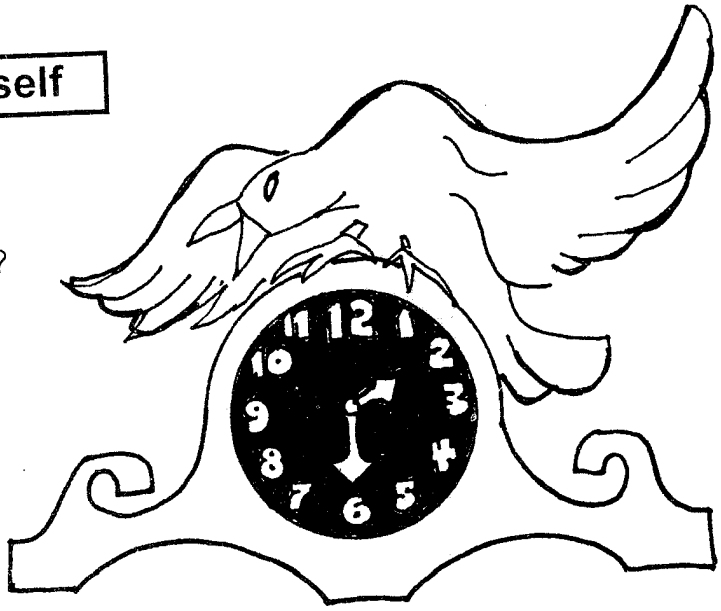

A. What time is it?

Example:

2:30

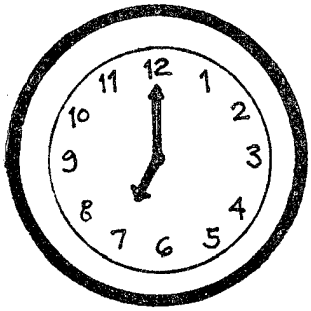

_____

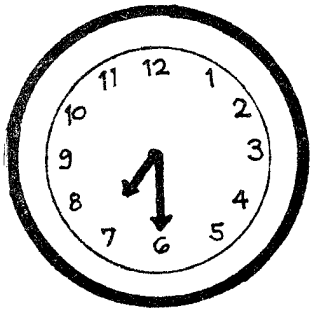

_____

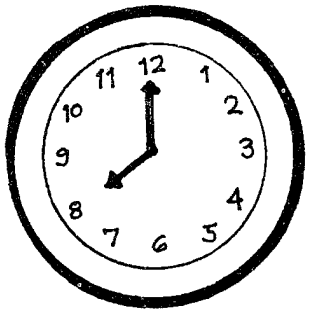

_____

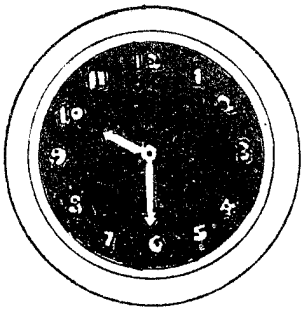

_____

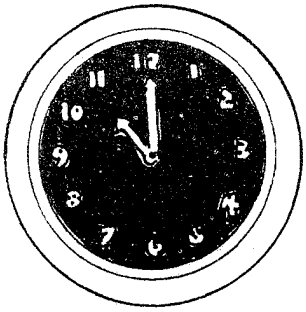

_____

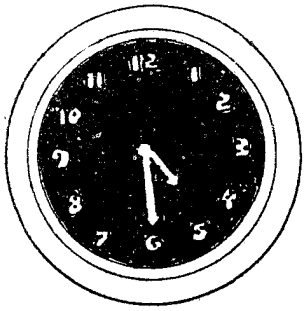

_____